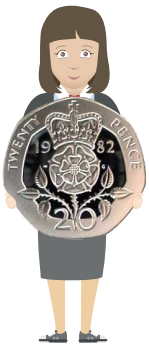

Change from 20p

Complete the table below.
Work out the change from 20p.

Scottish Friendly

Items bought	Total Cost	Money Given	Change
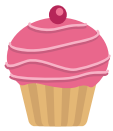	9p	20p	_____ p
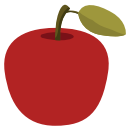	5p	20p	_____ p
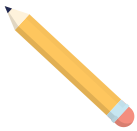	8p	20p	_____ p
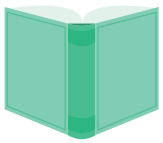	11p	20p	_____ p
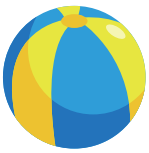	18p	20p	_____ p
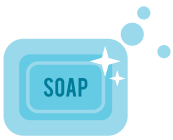	16p	20p	_____ p
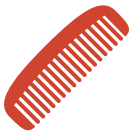	14p	20p	_____ p
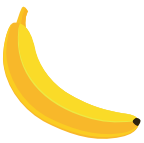	6p	20p	_____ p